Name: _____

For each example, fill in the bottom third, showing the sum of the two sine waves above.

1.

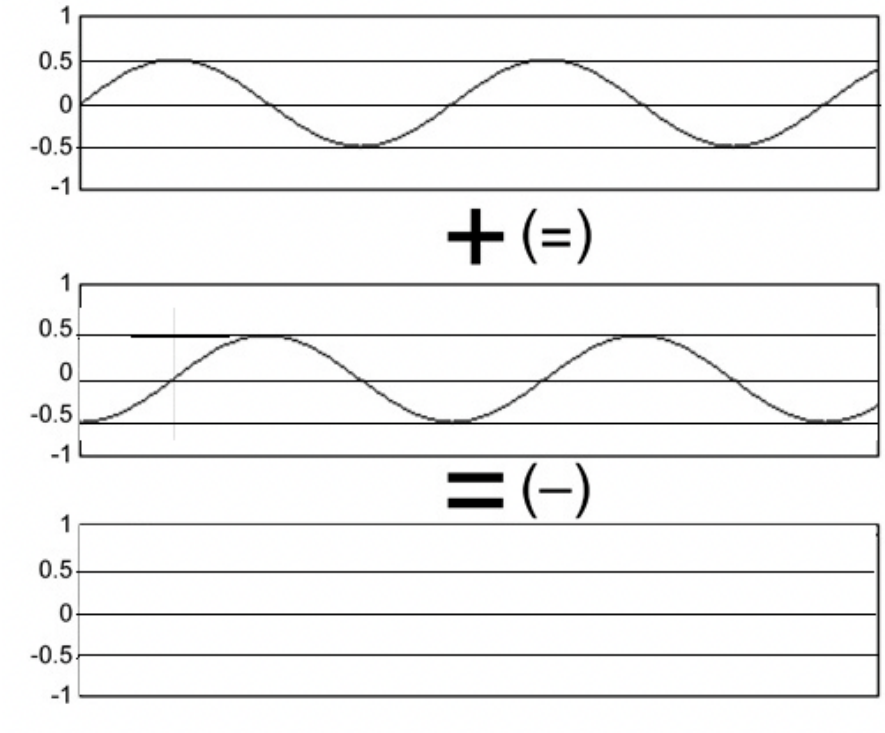

What is the difference between the top and middle sine waves? _____

_____

2.

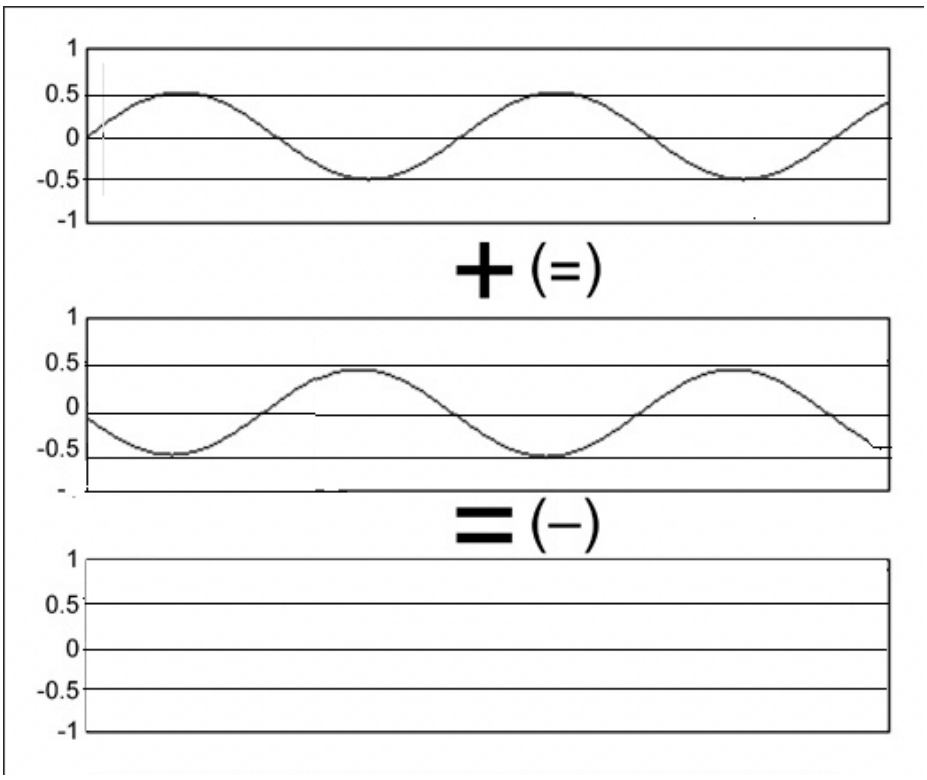

Is this constructive or destructive interference? _____

3.

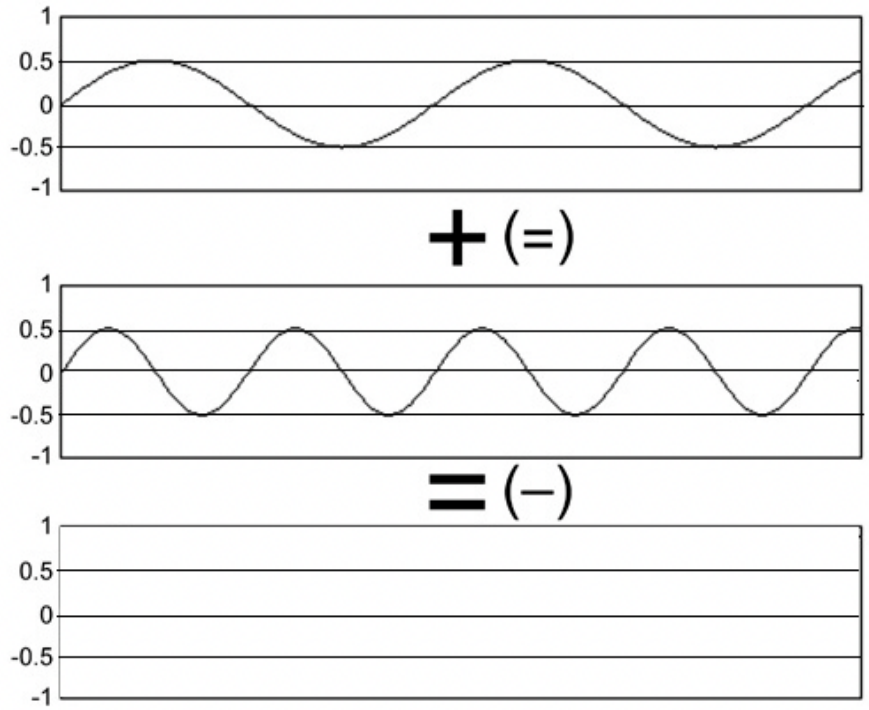

What is the difference between the top and middle sine waves? _____
_____

4.

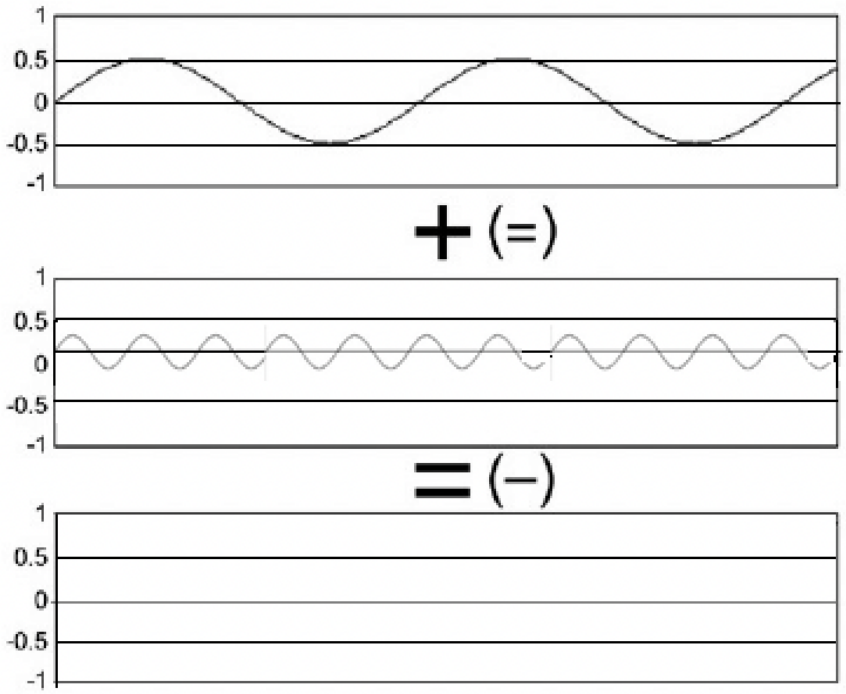

What are the differences between the middle sine waves in #3 and #4? _____
_____